



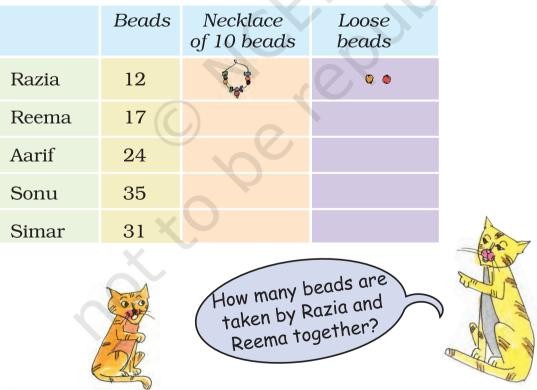
Give and Take

Kinnaree sells 💁 beads in the bazar. She sells loose 🚑 beads and 🧼 necklaces of 10 beads each.


Razia wants 12 beads. So Kinnaree gives her one necklace and two • loose beads.

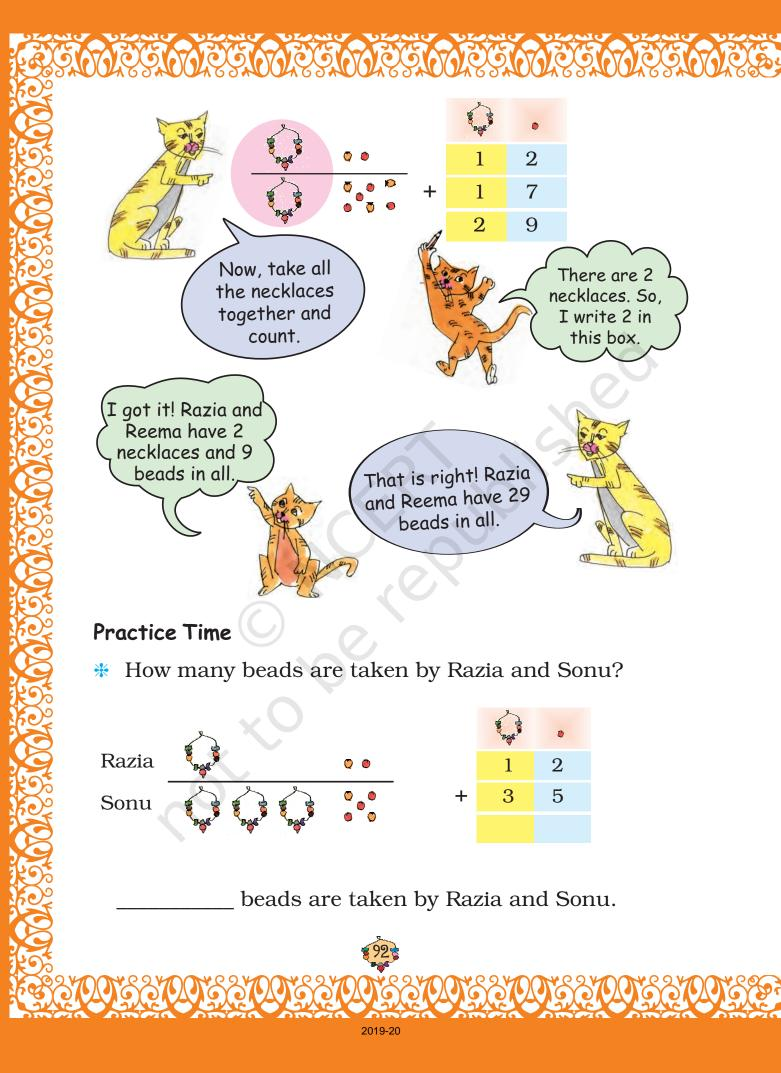
Now you find how many necklaces and loose beads the other children take.







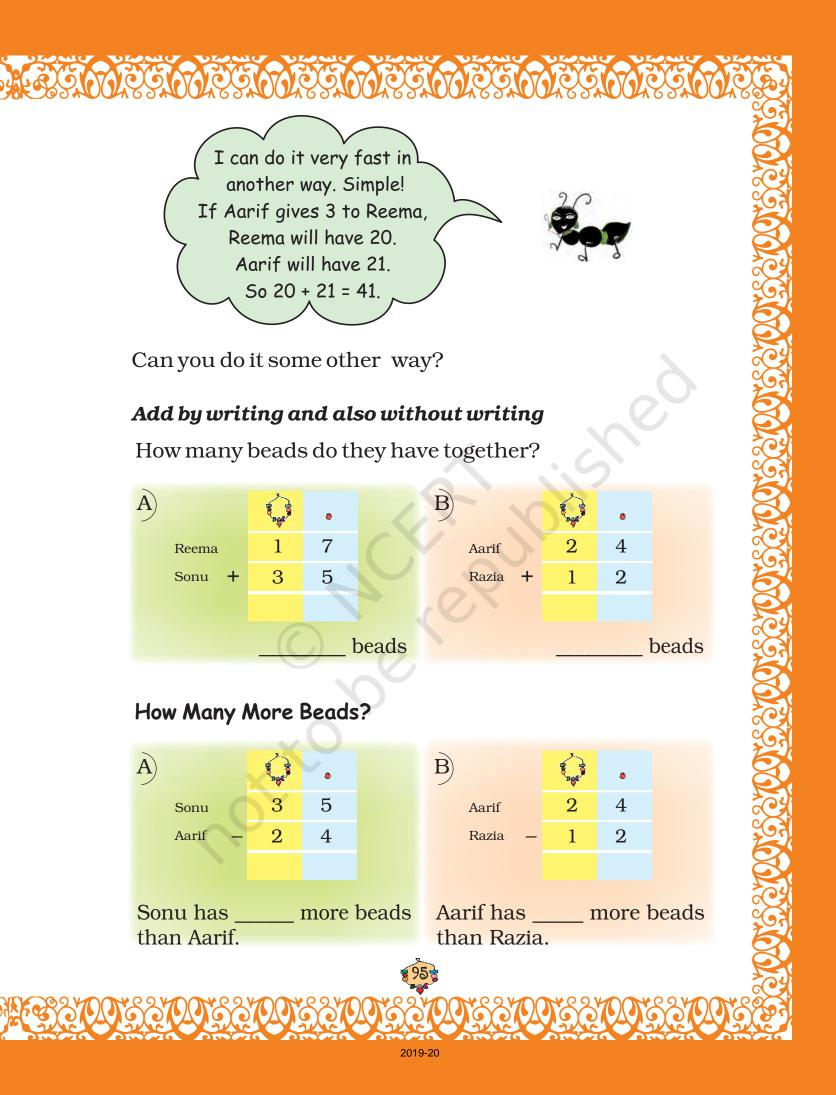
Encourage children to make groups of 10 using materials like beads, matchsticks, buttons etc. These concrete experiences will help develop their understanding.















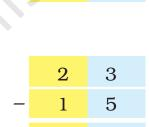


Practice Time: Also do it in your mind

* Tanisha has 17 pencils. Siya has 25 pencils. How many pencils are there in all?

Tanisha	1	7	If Siya gives 3 pencils, then Tanisha will have 20. Siya will have 22 pencils.
Siya +	2	5	
			(It is easy to add 20 + 22.)

- In Muneeza's class, there are 13 English story books and 22 Hindi story books. How many story books are there in all?
- Sakshi had 23 fruits. She ate 15 fruits. How many fruits are left?
- Daljeet has 35 marbles. Arvind has 25 marbles. How many marbles do they have in all?
- * Nisha has 32 bangles. Sukhi has 16 bangles. How many more bangles does Nisha have?



1

2

3

2

